CELLS alive! - Mitosis Cell Parts Worksheet

(Draw a line to the part in the [picture] and give its function.)

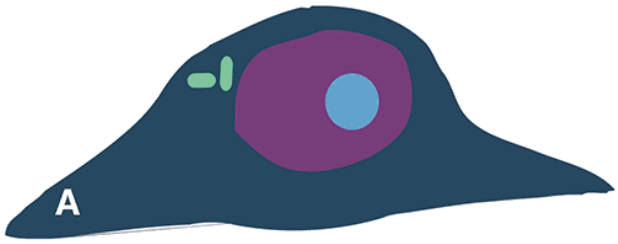

Nucleus [A] _____

Nucleolus [A] _____

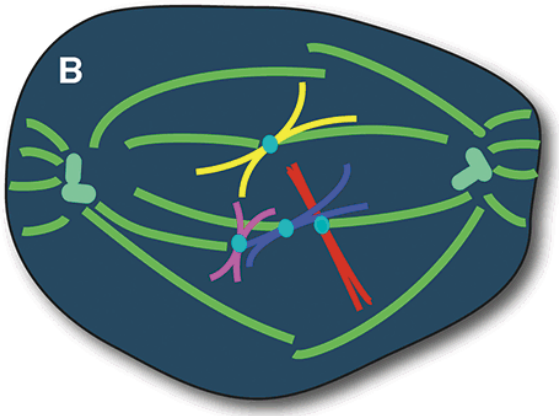

Kinetochore [B] _____

Chromatid [B] _____

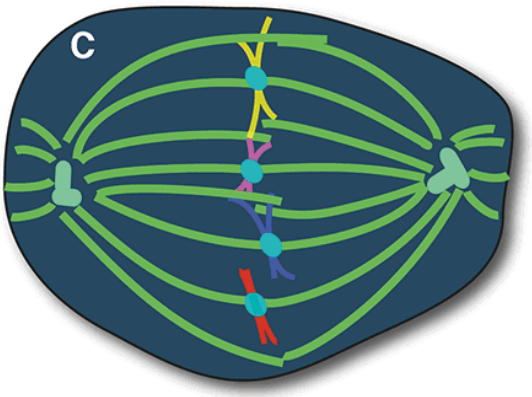

Spindle [C] _____

Microtubule [C] _____

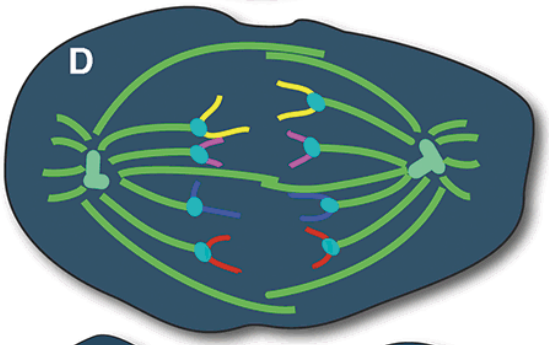

Cytoplasm [D] _____

Centrosome [D] _____

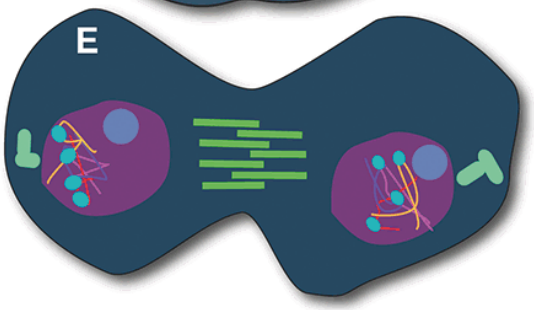

Cleavage Furrow [E] _____

Contractile Ring [E] _____

© cellsalive.com